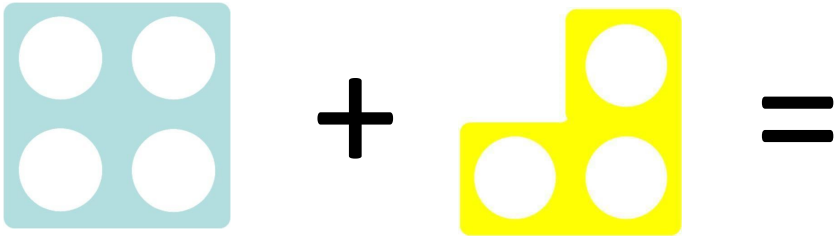

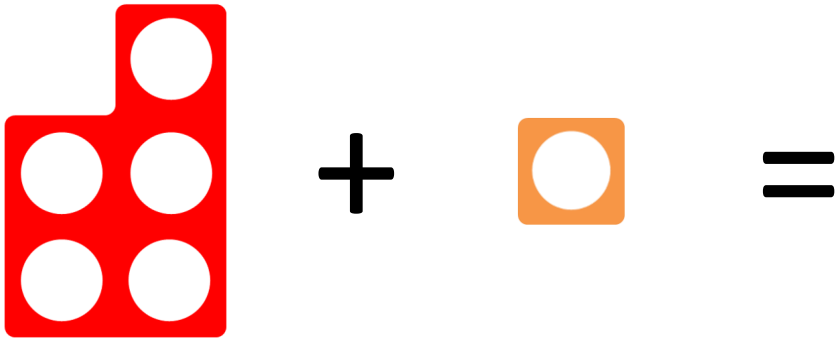

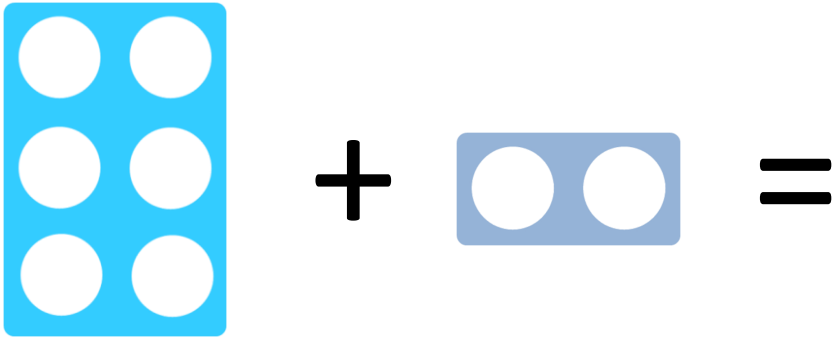

Use the Numicon tiles to help you work out these number sentences…

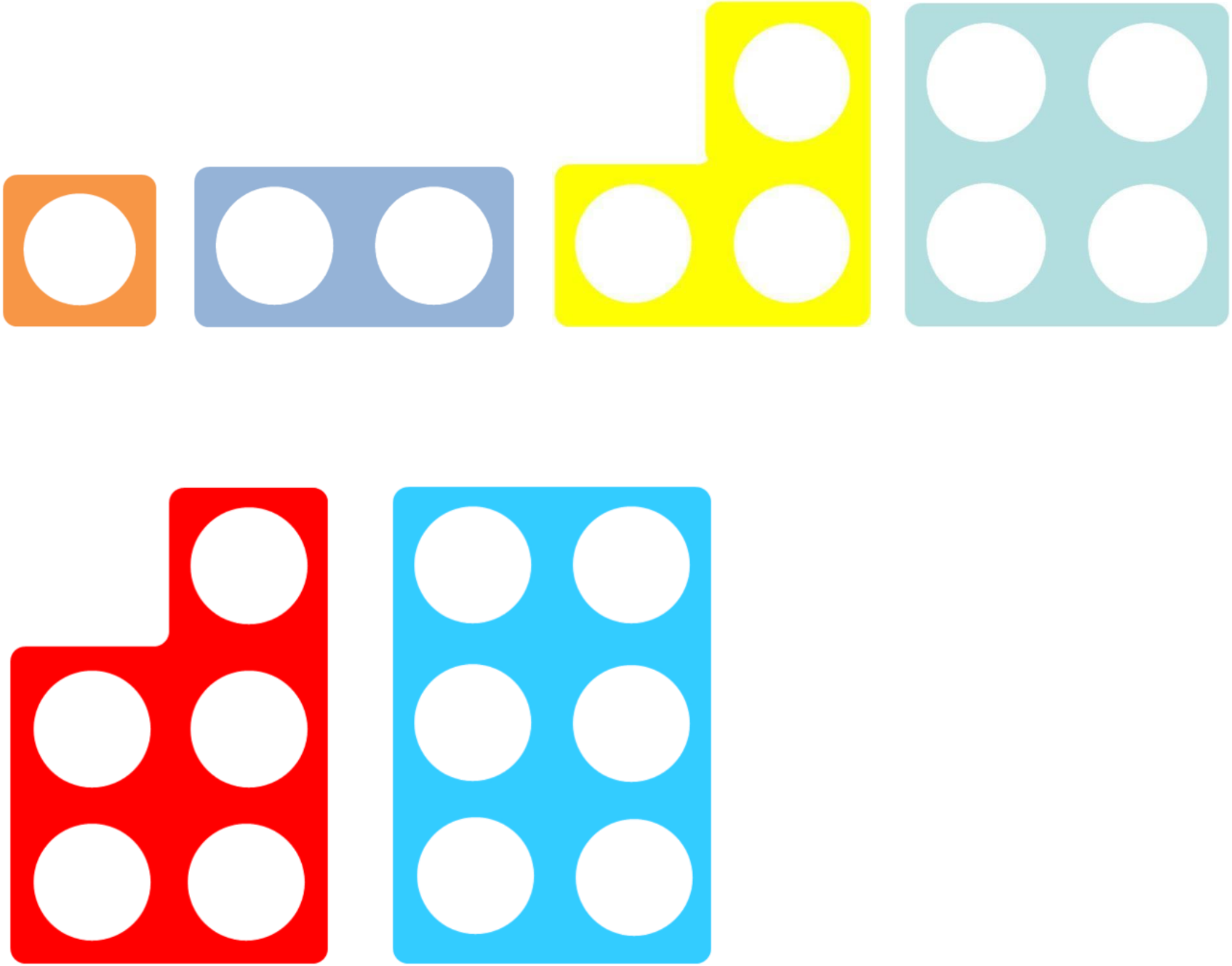

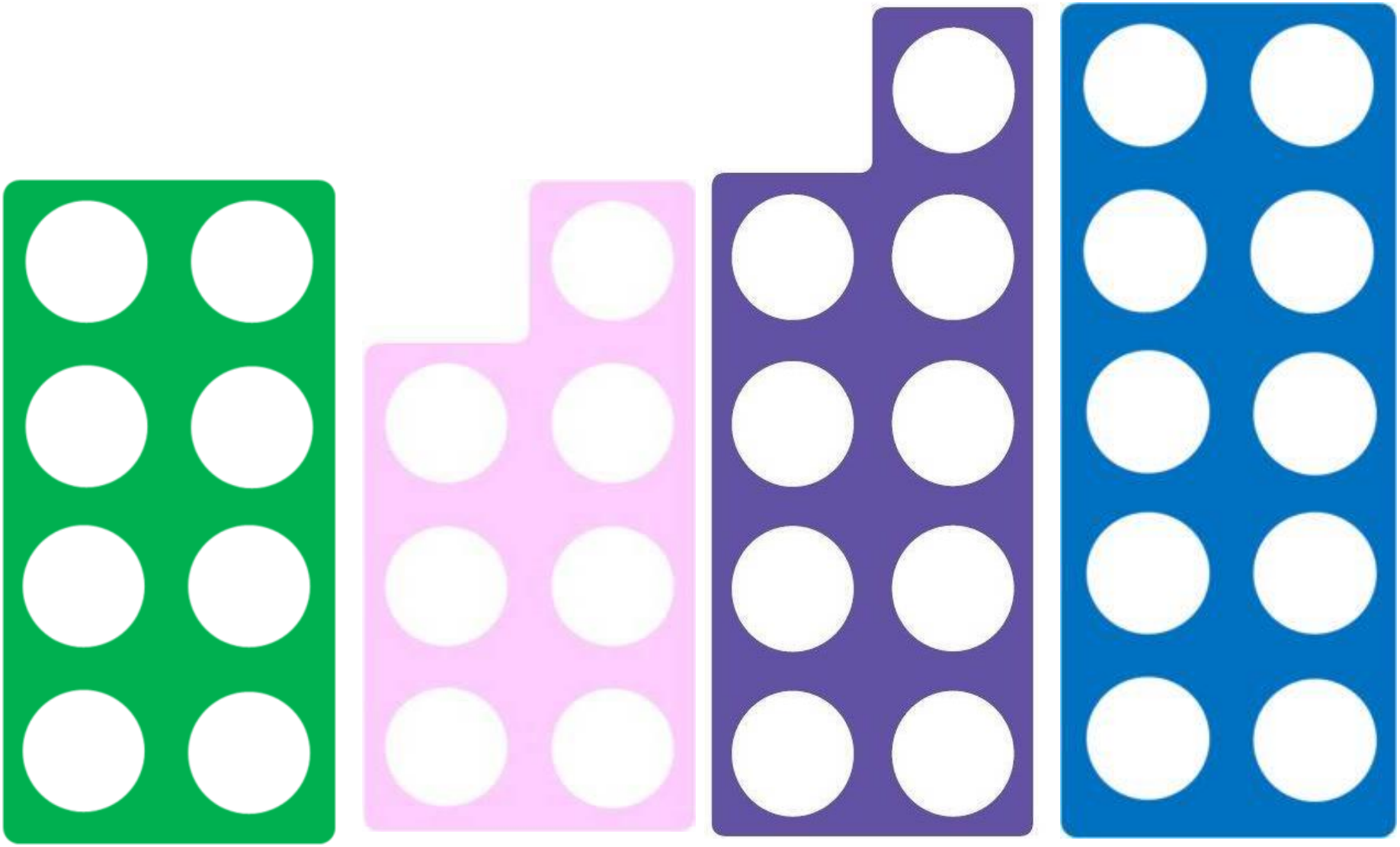

If you have a printer you could cut out the tiles to make your own number sentences then write them out.